#LIFEworkbalance

We have started a #LIFEworkbalance campaign and we need your help to complete our LIFE/work balance survey.

We hope to publish the results soon, so please give 15 minutes of your time to help us get a true picture of school life.

Want to be a part of this campaign? Take the survey on our website and share it with your colleagues!

© Classroom Secrets Limited 2019

Year 1– Summer Block 2 – Fractions – Quarter of a Quantity

About This Resource:

This PowerPoint has been designed to support your teaching of this small step. It includes a starter activity and an example of each question from the Varied Fluency and Reasoning and Problem Solving resources also provided in this pack. You can choose to work through all examples provided or a selection of them depending on the needs of your class.

National Curriculum Objectives:

Mathematics Year 1: (1F1b) Recognise, find and name a quarter as one of four equal parts of an object, shape or quantity
Mathematics Year 1: (1M1) Compare, describe and solve practical problems for mass/weight [for example, heavy/light, heavier than, lighter than, half, quarter]

More Year 1 Fractions resources.

Did you like this resource? Don't forget to review it on our website.

CLASSROOM Secrets
© Classroom Secrets Limited 2018

Step 4: Quarter of a Quantity

© Classroom Secrets Limited 2018

Introduction

How is the pizza split equally?

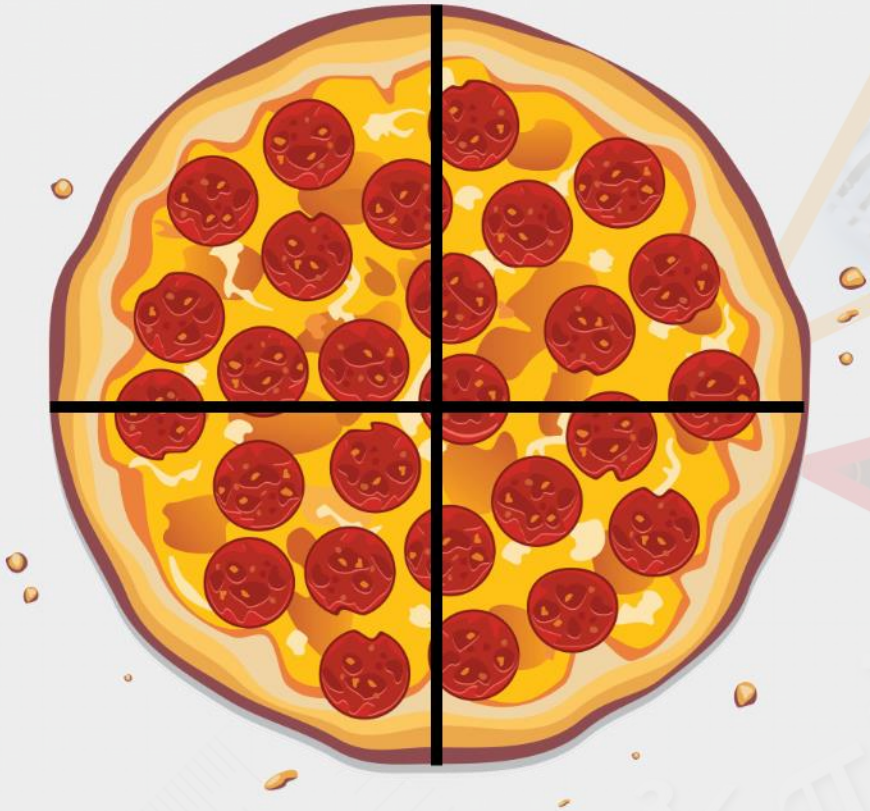

© Classroom Secrets Limited 2018

Introduction

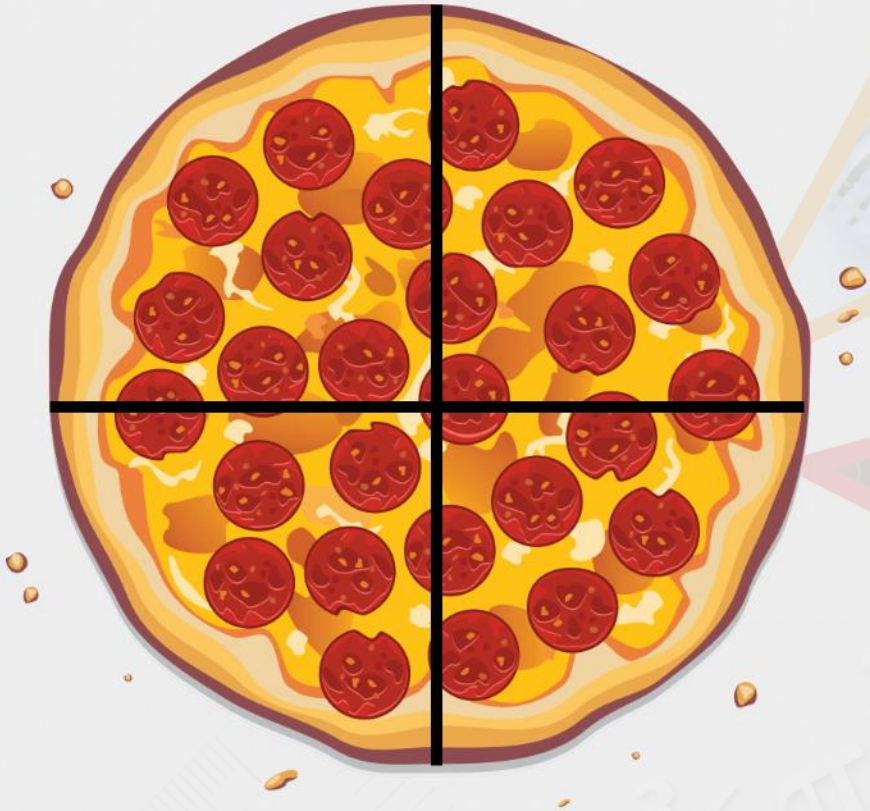

How is the pizza split equally?

The pizza is cut into 4 equal slices.

© Classroom Secrets Limited 2018

Varied Fluency 1

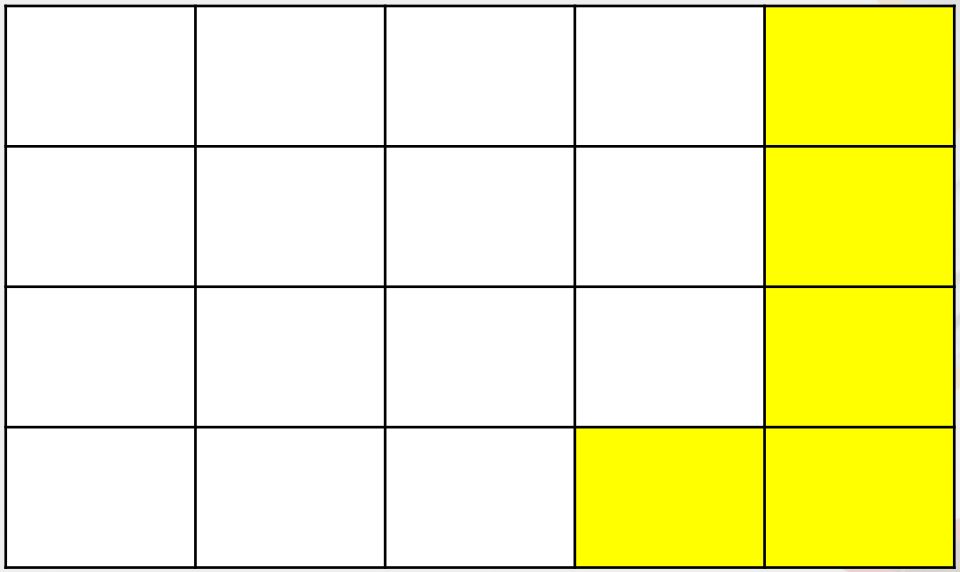

Complete the statement based on the picture below.

There are _____ boxes. One quarter of _____ is _____.

© Classroom Secrets Limited 2018

Varied Fluency 1

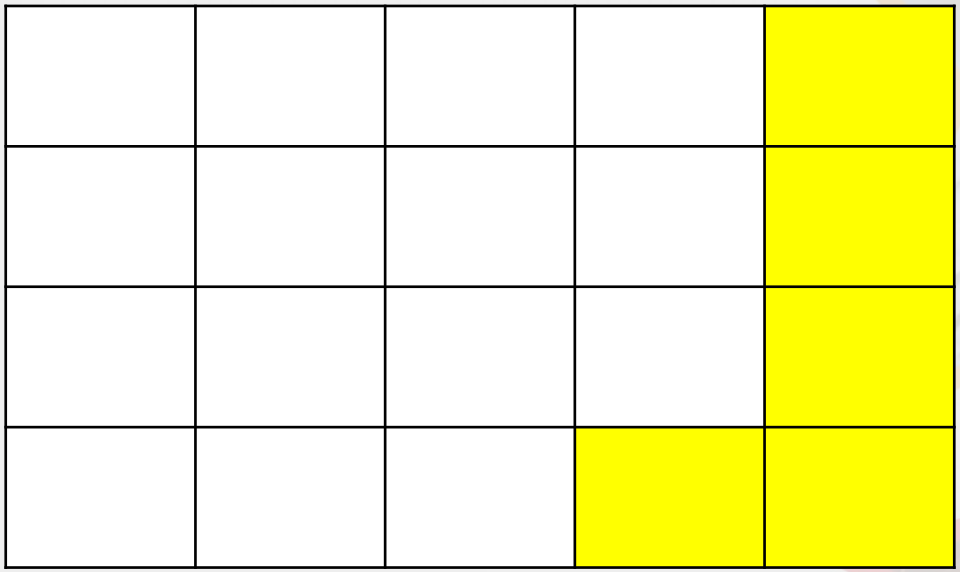

Complete the statement based on the picture below.

There are __20__ boxes. One quarter of __20__ is __5__.

CLASSROOM Secrets
© Classroom Secrets Limited 2018

Varied Fluency 2

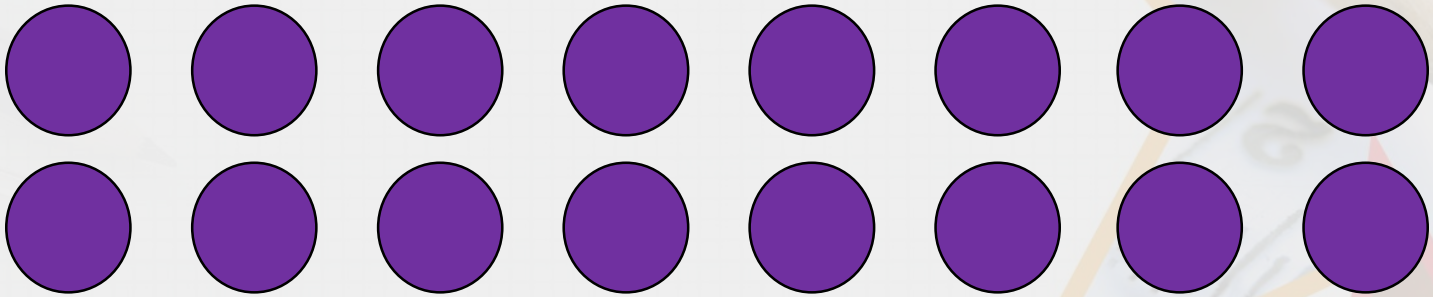

Use the counters to complete the statement.

One quarter of 16 is _____.

© Classroom Secrets Limited 2018

Varied Fluency 2

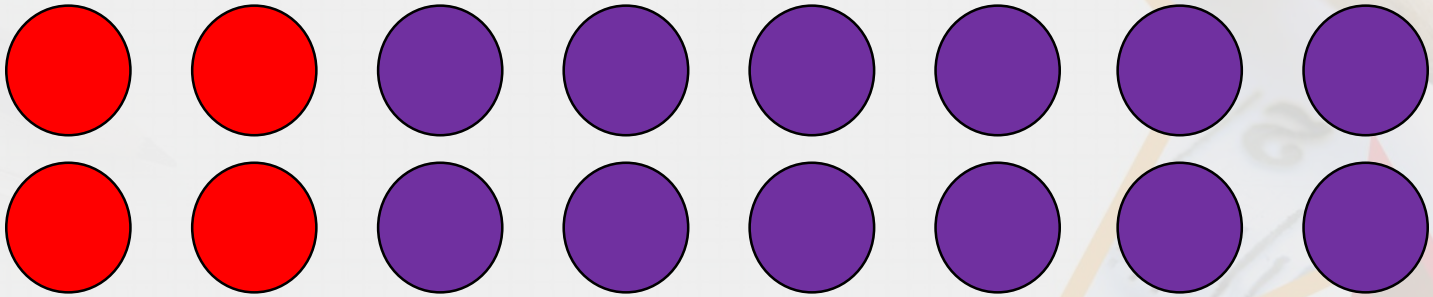

Use the counters to complete the statement.

One quarter of 16 is __4__.

© Classroom Secrets Limited 2018

Varied Fluency 3

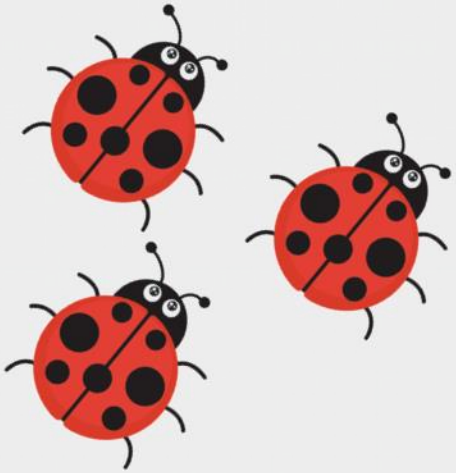

Here is one quarter.

What is the total?

© Classroom Secrets Limited 2018

Varied Fluency 3

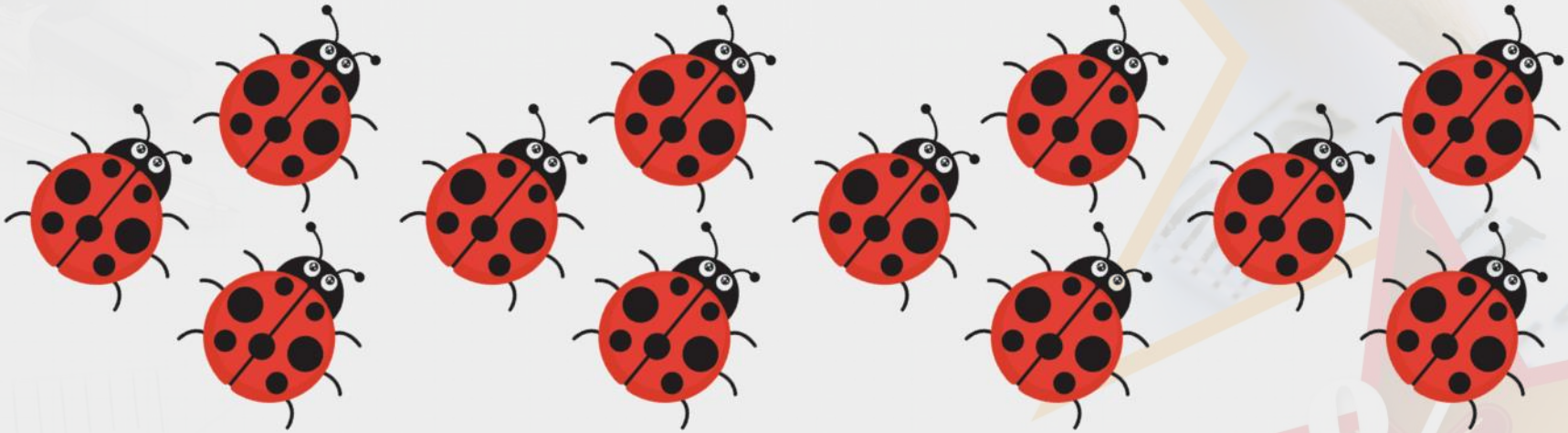

Here is one quarter.

What is the total?

12

© Classroom Secrets Limited 2018

Varied Fluency 4

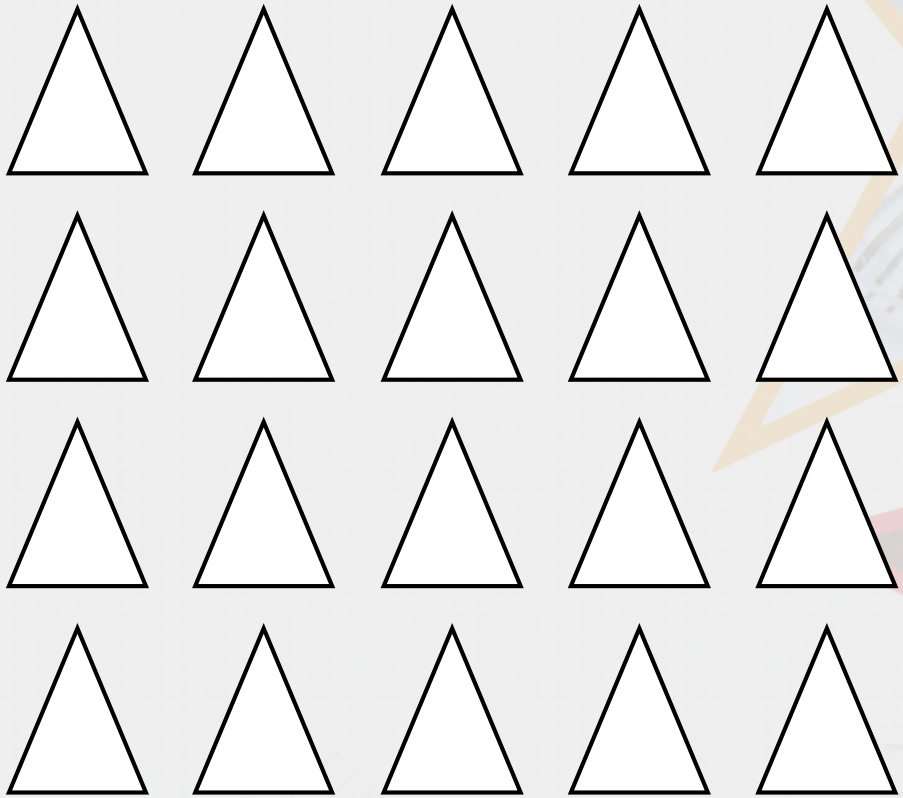

Colour one quarter of the triangles.

© Classroom Secrets Limited 2018

Varied Fluency 4

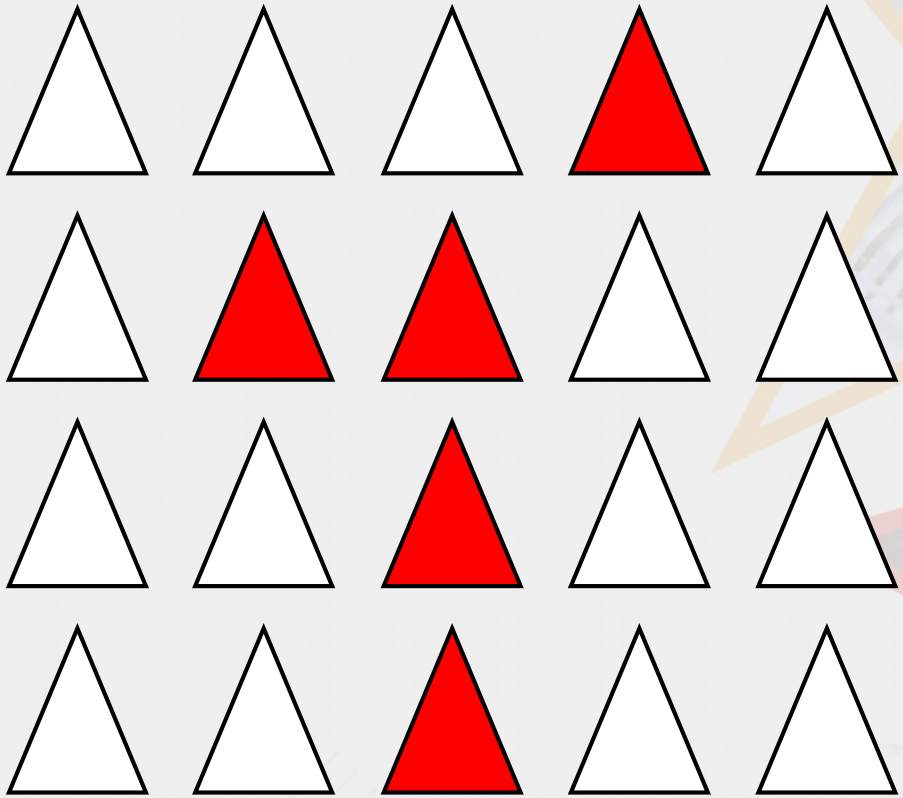

Colour one quarter of the triangles.

© Classroom Secrets Limited 2018

Reasoning 1

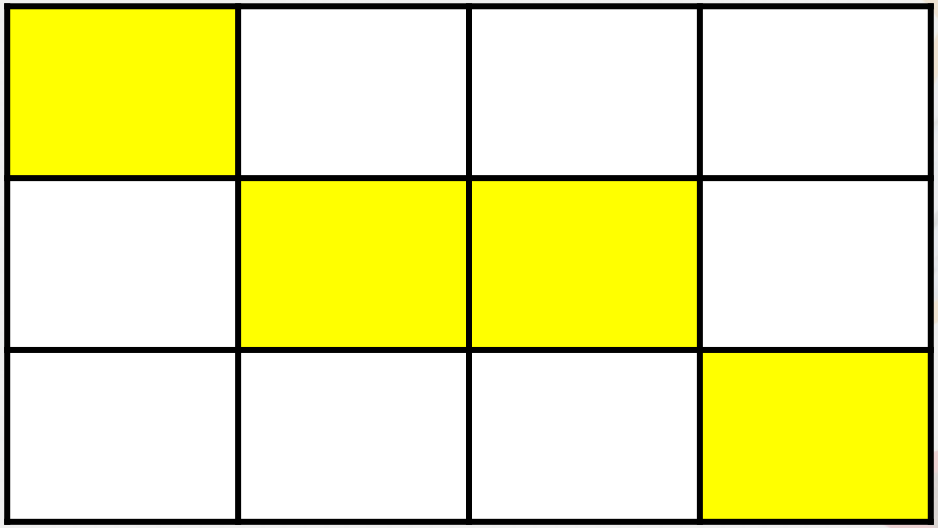

Lydia thinks she has coloured in one quarter of the cubes. Is she correct?

How do you know?

CLASSROOM Secrets
© Classroom Secrets Limited 2018

Reasoning 1

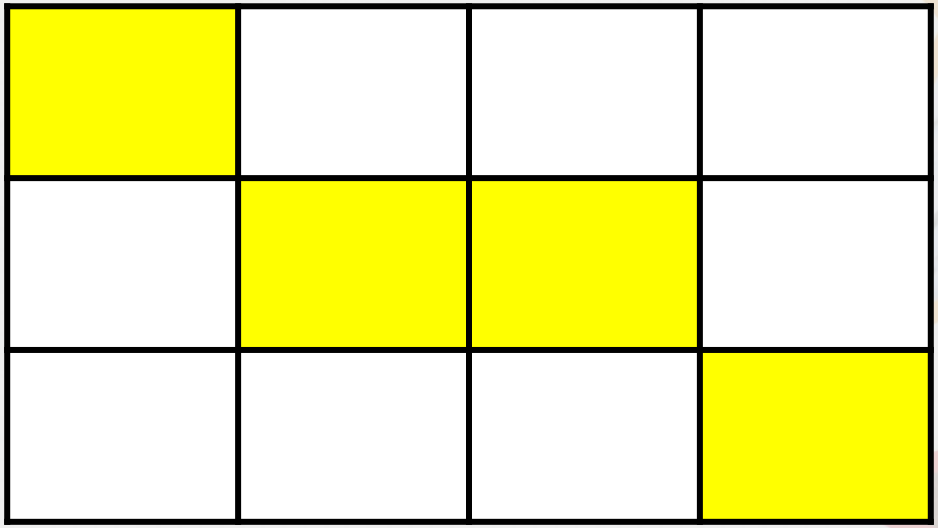

Lydia thinks she has coloured in one quarter of the cubes. Is she correct?

How do you know?

Lydia is incorrect because…

CLASSROOM Secrets
© Classroom Secrets Limited 2018

Reasoning 1

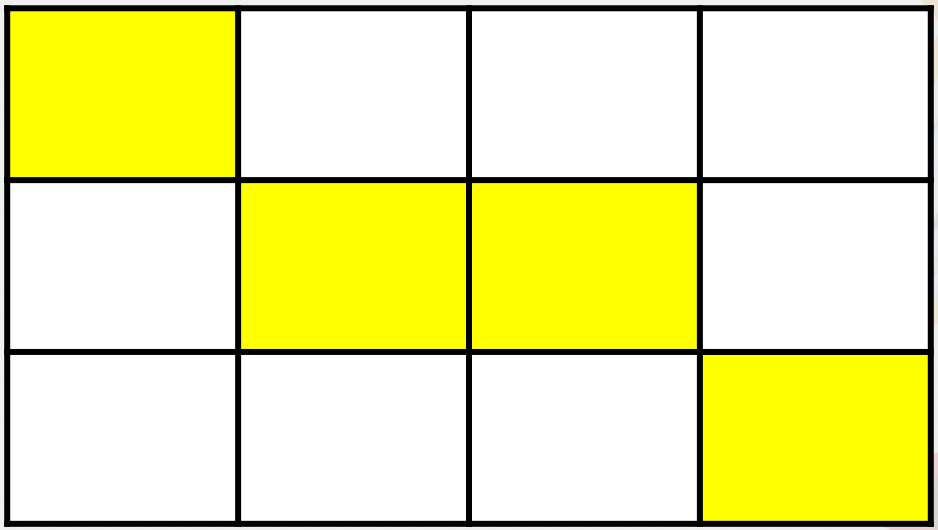

Lydia thinks she has coloured in one quarter of the cubes. Is she correct?

How do you know?

Lydia is inocrrect because there are 12 equal parts and one quarter of 12 is 3.
She needs to colour 3 parts, not 4.

CLASSROOM Secrets
© Classroom Secrets Limited 2018

Reasoning 1

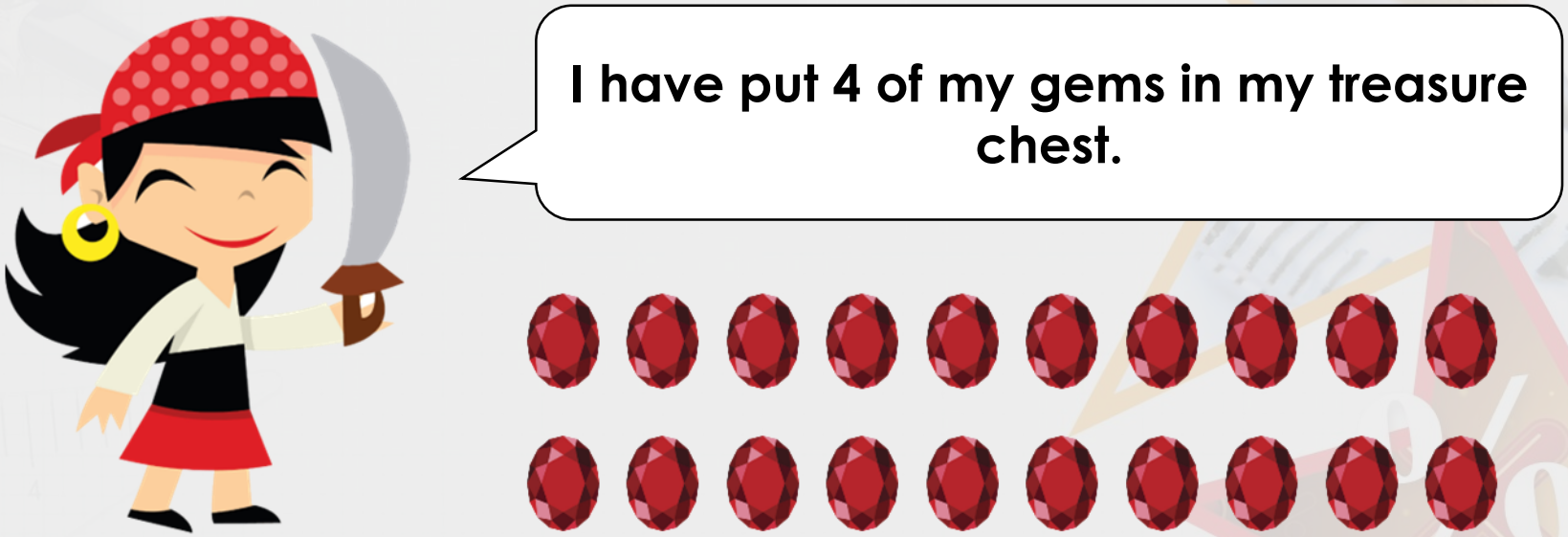

Pirate Paula needs to put one quarter of her gems in her treasure chest.

What mistake has Pirate Paula made?

CLASSROOM Secrets
© Classroom Secrets Limited 2018

Reasoning 1

Pirate Paula needs to put one quarter of her gems in her treasure chest.

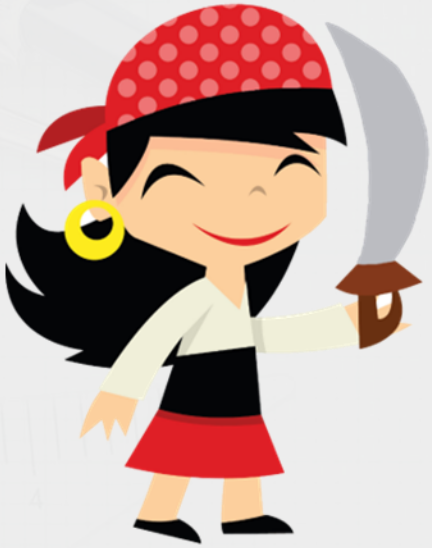

I have put 4 of my gems in my treasure chest.

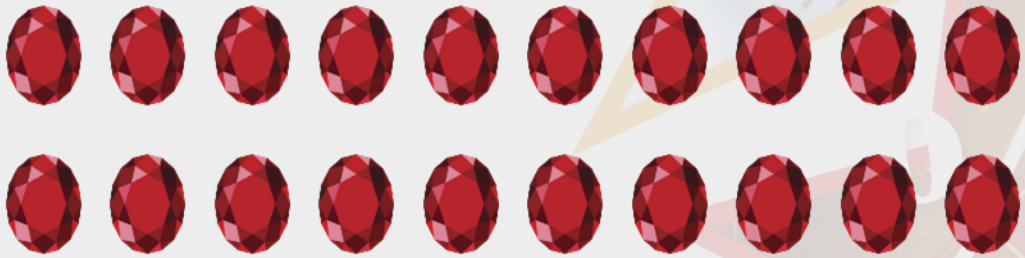

What mistake has Pirate Paula made?
Pirate Paula has not shared her gems…

CLASSROOM Secrets
© Classroom Secrets Limited 2018

Reasoning 1

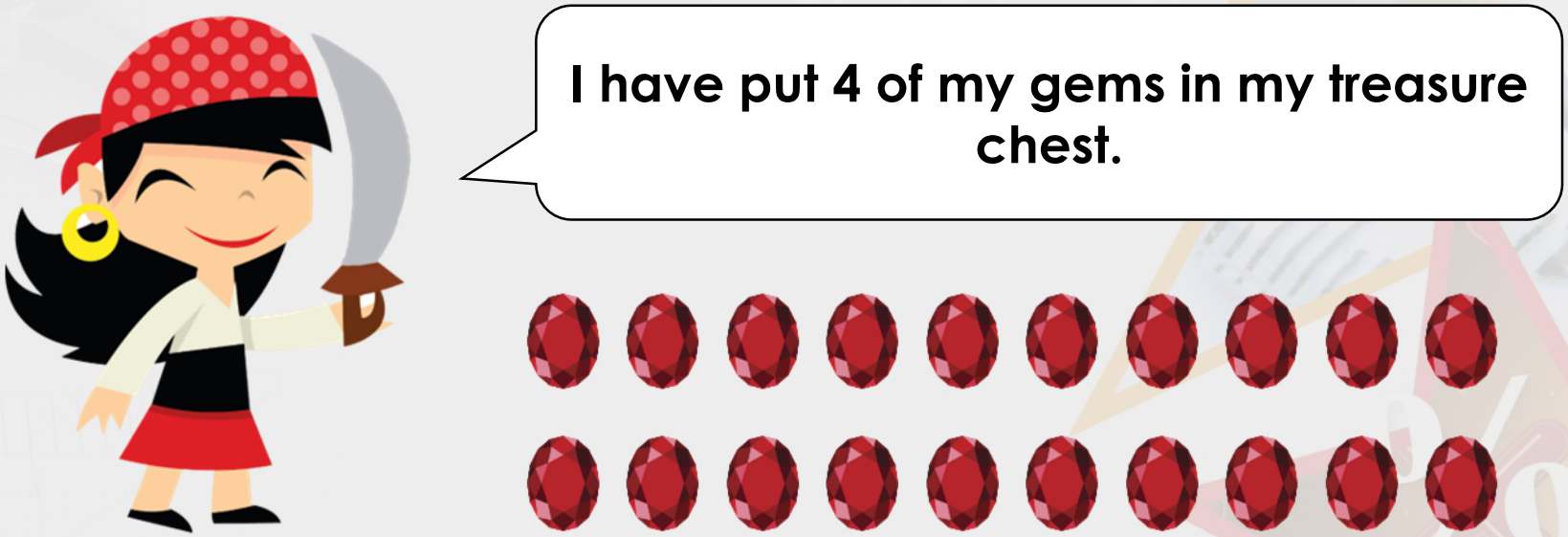

Pirate Paula needs to put one quarter of her gems in her treasure chest.

What mistake has Pirate Paula made?

Pirate Paula has not shared her gems into 4 equal groups. She should have put away 5 gems.

CLASSROOM Secrets
© Classroom Secrets Limited 2018

Problem Solving 1

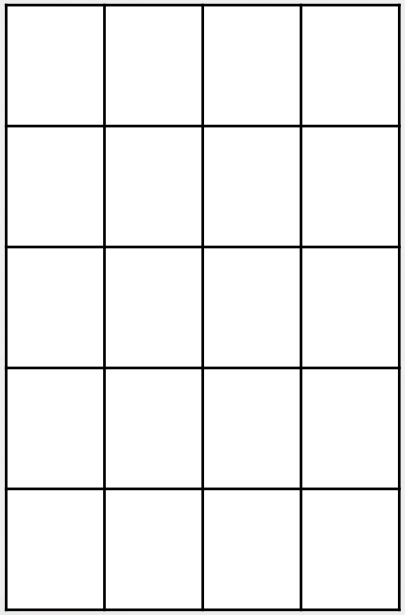

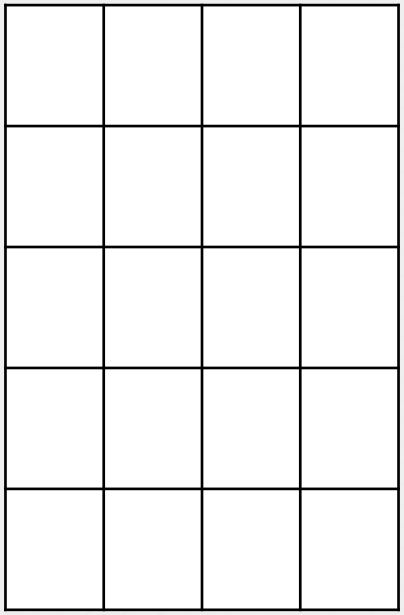

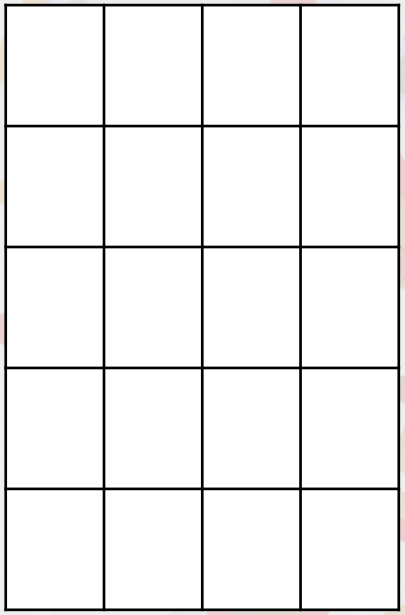

Find three different ways to shade a quarter of the shapes.

© Classroom Secrets Limited 2018

Problem Solving 1

Find three different ways to shade a quarter of the shapes.

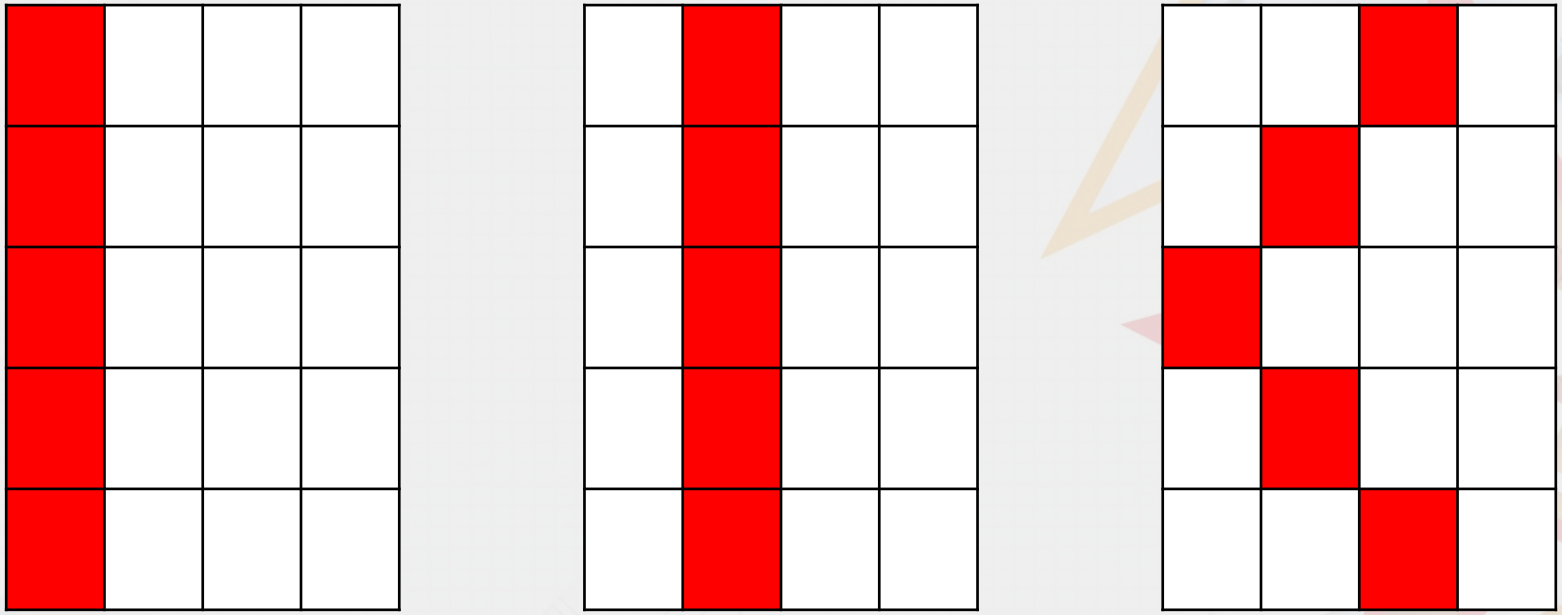

Any 5 parts need to be shaded, e.g.

CLASSROOM Secrets
© Classroom Secrets Limited 2018